Factorpus

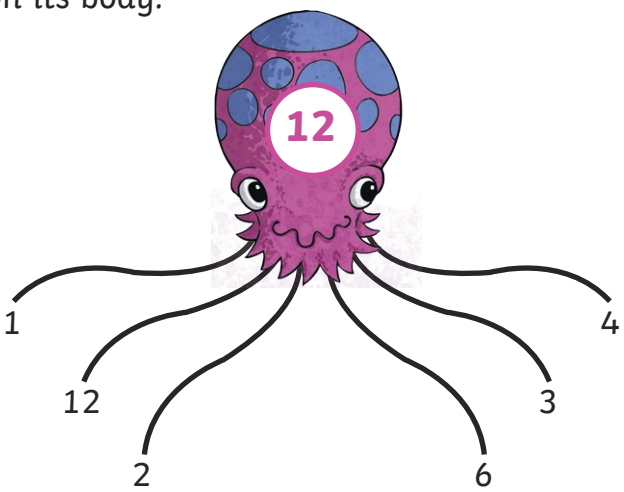

This is a factorpus. Like an octopus, it has lots of tentacles but, on a factorpus, each tentacle is a factor of the number on its body.

For each factorpus below, draw on the correct number of legs by finding all the factors of that number. Remember, to find all the factors of a number, you need to find all the pairs of numbers that multiply together to make the product on the factorpus' head.

1. 15 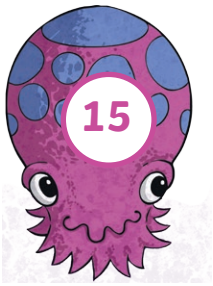	2. 24 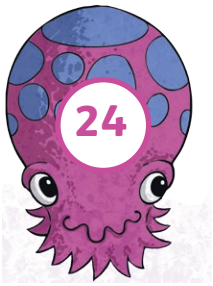
3. 30 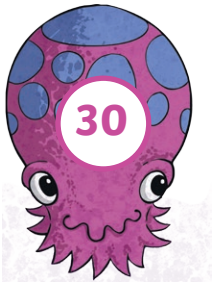	4. 64 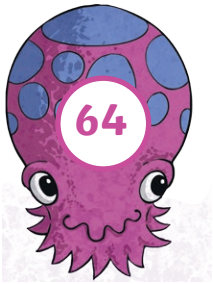

Factorpus **Answers**

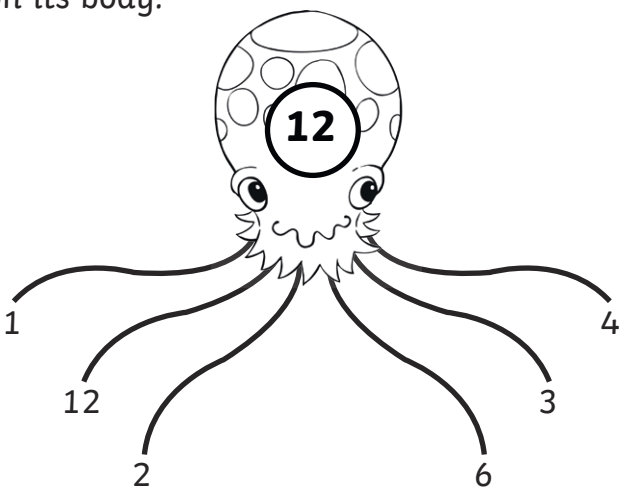

This is a factorpus. Like an octopus, it has lots of tentacles but, on a factorpus, each tentacle is a factor of the number on its body.

For each factorpus below, draw on the correct number of legs by finding all the factors of that number. Remember, to find all the factors of a number, you need to find all the pairs of numbers that multiply together to make the product on the factorpus' head.

1. 15

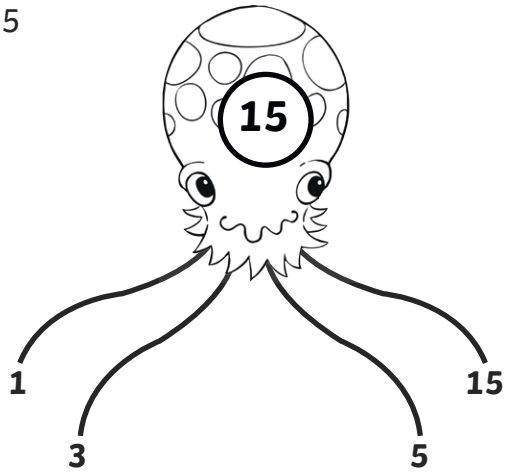

2. 24

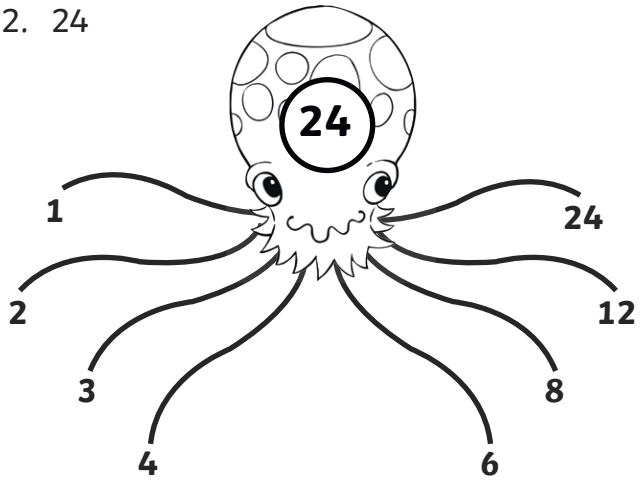

3. 30

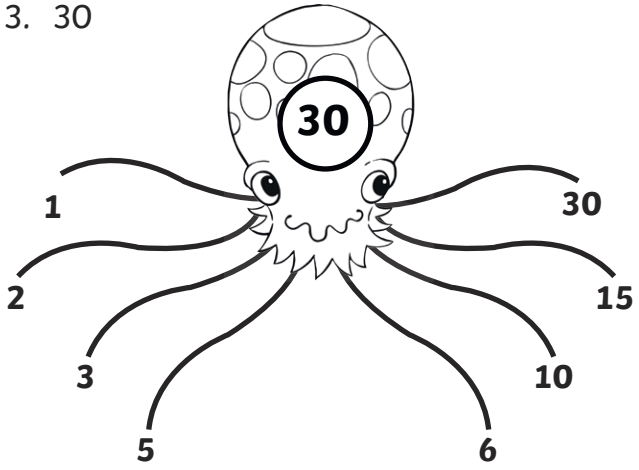

4. 64

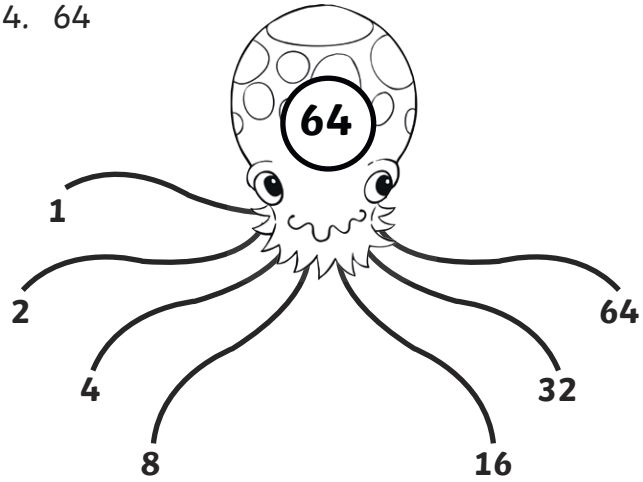